Name: _____ Period:_____

Types of Maps

Write at least <u>three</u> important things about each type of map.

Type of Map	Important Information about the type of map	Picture of map type
Political Map	1. 2. 3.	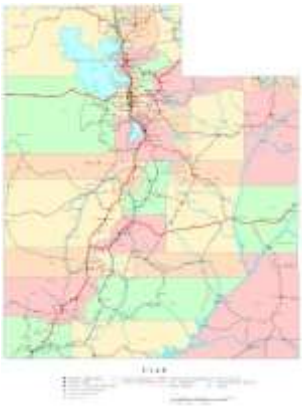
Road Map	1. 2. 3.	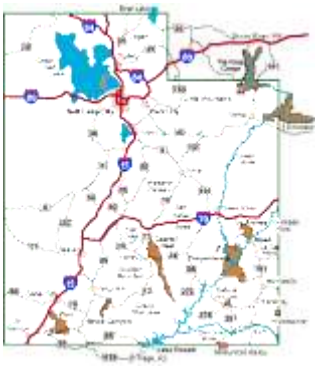
Thematic Map	1. 2. 3.	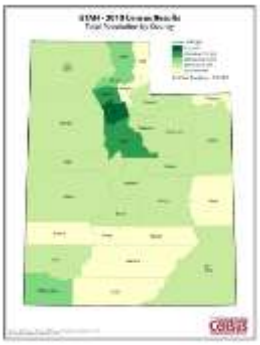
Physical Map	1. 2.	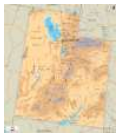

	3.	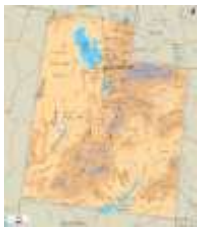
Climate Map	1. 2. 3.	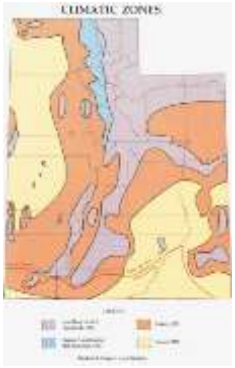
Topography Map	1. 2. 3.	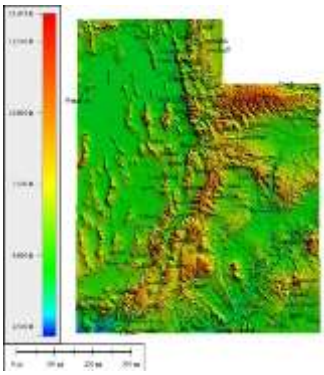
Economic or Resource Map	1. 2. 3.	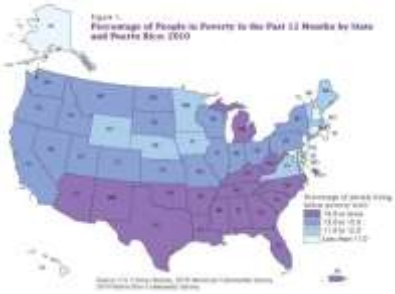